DOWNLOAD FROM : https://rrbexamportal.com/

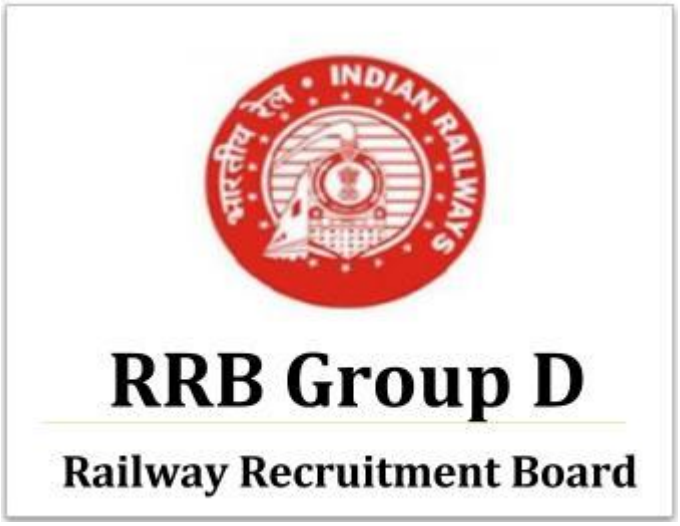


# (Papers) RRB Group D : Exam Paper & Answer Key
# Date: 01 Oct 2018 Shift-3 (Reasoning)

## Q1. Read the statements and identify the logically correct conclusion from the given information.

**Statement:** "The pedestrian crossing is a few feet away, it is safe to use it." says a mother to her child.
**Conclusions:**
i. Pedestrians should use pedestrian crossing for safety.
ii. All the children know what is pedestrian crossing.

a. Only conclusion I follows
b. Both I and II follow
c. Only conclusion II follows
d. Neither I nor II follows

## Q2. Which of the statements is sufficient to answer the question?
## Find the total number of students in a class if the class has some boys and girls.

**Statements:**
I. The number of boys in a class is 10.
II. The number of girls in a class is 2 more than the number of boys.

DOWNLOAD FROM : https://rrbexamportal.com/ COURTESY : RRB

DOWNLOAD FROM : https://rrbexamportal.com/

a. Only statement II is sufficient
b. Either statement I or II is sufficient
c. Both statements I and II are sufficient
d. Only statement I is sufficient

## Q3. In a code language. TURN is written as STQM What is the code for LIMP?

a. KHLP
b. KHNQ
c. KHLO
d. JHLO

## Q4. Select the option that is related to the third word on the same basis as the second word is related to the first word. Magnetic field : Oersted : : Power : ?

a. Litre
b. Volt
c. Watt
d. Metre

## Q5. Kalyan is twice as old as his sister and five times younger than his father. After two years their combined age will be 58. How old is Kalyan's sister now?

a. 5
b. 4
c. 6
d. 3

## Q6. If east becomes north-east, what will be north become?

a. North-west
b. North-east
c. West
d. East

## Q7. 3 R # 2 A S K 5 % T 7 & N Y X B / L Q @ 1 If the second half of the above series is reversed then using the new

DOWNLOAD FROM : https://rrbexamportal.com/ COURTESY : RRB

DOWNLOAD FROM : https://rrbexamportal.com/

**series find the missing term.**
**%2 : /$3 : : @Y$ : .....**

a. 7XR
b. TB#
c. BT#
d. %#K

## Q8.

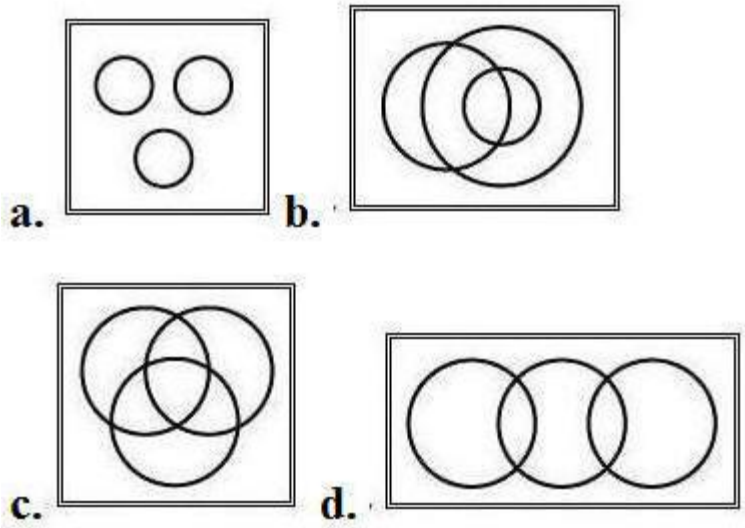

Choose the correct Venn diagram which represents the given words:
## "Utensils, Furniture, Clothes"

## Q9. A statement is followed by two arguments. Decide which of the arguments is/are strong with respect to the statement.

**Statement:** Too much of pain killer affects the liver.
**Arguments:**
i. Yes, for all small aches we should avoid taking pain killers.
ii. No, when we have the comfort of gulping a tablet; why to bear the pain?

a. Only argument I is strong.
b. Both I and II are strong
c. Only argument II is strong.
d. Neither I nor II is strong.

DOWNLOAD FROM : https://rrbexamportal.com/ COURTESY : RRB

DOWNLOAD FROM : https://rrbexamportal.com/

## Q10. If L stands for + M stands for - , N stands for x . P stands for ÷ then what is the value of 7NI2L48P4M6

a. 98
b. 90
c. 94
d. 92

## Q11.

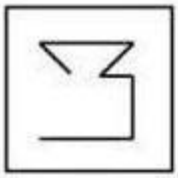

**The above figure is embedded in any of these four figures. The correct picture containing the above picture is:**

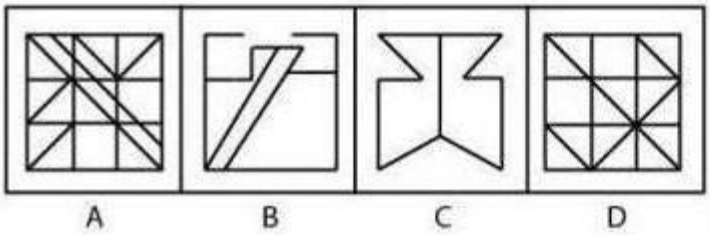


a. C
b. D
c. B
d. A

## Q12. Choose the best suitable Venn diagram for the following words.
## "Metal, Gold, Platinum"

DOWNLOAD FROM : https://rrbexamportal.com/ COURTESY : RRB

DOWNLOAD FROM : https://rrbexamportal.com/

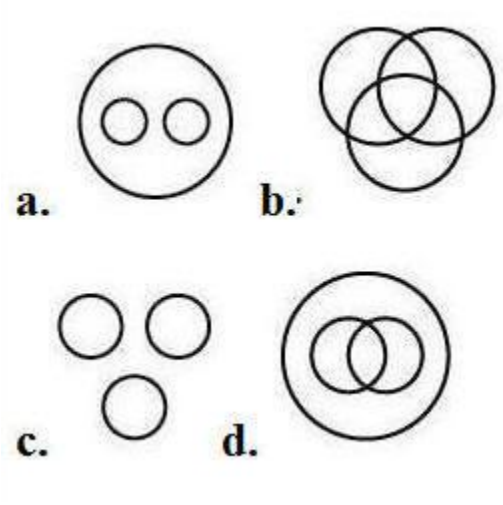


**Q13. Out of the four option figures, three are similar in a certain manner. However, one figure is NOT like the other three.**
**Select the figure which is different from the rest.**

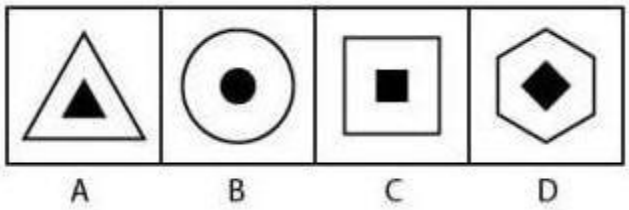


a. C
b. B
c. D
d. A

**Q14. Select the option that is related to the third word on the same basis as the second word is related to the first word.**
**Sound : Ear : : Scent :**

a. Feel
b. Think
c. Smell
d. Nose

DOWNLOAD FROM : https://rrbexamportal.com/ COURTESY : RRB

# RRB GROUP-D EXAM Study Kit

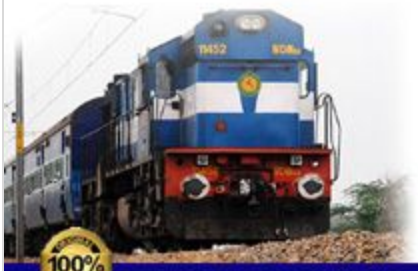

- 100% Exam Syllabus Covered
- 7 Books, 500+ Pages
- Mock Practice Tests
- 1 Year Current Affairs

SPECIAL OFFER

~~₹ 3,000/-~~

₹1,499/- Only

For RRB Exam Courses & Study Materials Call Us at: +91-8800734161

## What you will get:

- 100% Syllabus Covered in Printed format.
- Total 7 Books (700+ Pages)
- 4 Books for : Mathematics, General Intelligence & Reasoning, General Science, General Awareness.
- 1 Book for - 5 Mock Tests Practice Book
- 1 Book for One Year Special Current Affairs
- 1 Book for - RRB Exams Introduction
- Guidance & Support from Our Experts

**Price of the Kit:**

~~Rs. 3,000~~

**Rs. 1,499/-**

*(Limited time Offer)*

Buy Online

VISA Maestro MasterCard RuPay

Net Banking

## Order Online (100% Safe)

**अन्य भुगतान विकल्प (Offline Payment Options)**

50% OFF

CLICK HERE

**Disclaimer: rrbexamportal.com is not at associated with Railway Recruitment Board,**

**For RRB official website visit - www.rrcb.gov.in**

DOWNLOAD FROM : https://rrbexamportal.com/

## Q15. How is Srilekha's brother's only sister's father's sister related to her?

a. Paternal Aunt
b. Sister
c. Mother
d. Grandmother

## Q16.

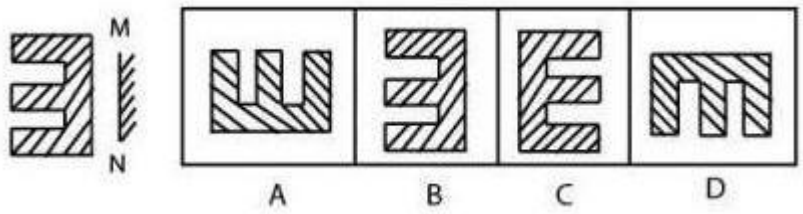

Find the mirror image of the given figure if the mirror is placed at line MN.

a. D
b. B
c. A
d. C

## Q17. Read the following statement and the arguments that follow. Decide which of the arguments is strong.

**Statement:** Young entrepreneurs should be encouraged.
**Arguments:**
1. Yes, it helps in the industrial development of the country and reduces the burden on the employment market.
2. No They are not experienced and may make losses.

a. A Only argument I is strong
b. Either argument I or II is strong
c. Neither argument I nor II is strong
d. Only argument II is strong

## Q18. You are given a question and two statements. Identify which of the statements is/are necessary/sufficient to answer the question.
## How is Rajesh related to Vijay?

DOWNLOAD FROM : https://rrbexamportal.com/ COURTESY : RRB

DOWNLOAD FROM : https://rrbexamportal.com/

**Statement:**
I. Rajesh is the only son of Vijay's mother-in-law.
II. Veena is Rajesh's only sister.

a. Data in I alone is sufficient
b. Data in both I and II together are not sufficient
c. Data either in I alone or II alone are sufficient
d. Data in II alone is sufficient

## Q19.

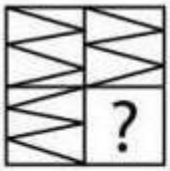


**Choose the correct picture that replaces the (?) symbol above with t**

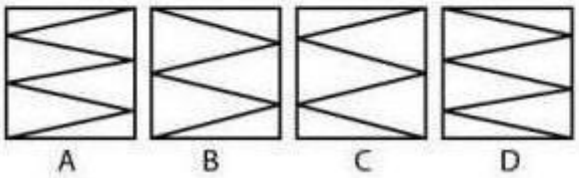


a. A
b. D
c. C
d. B

## Q20. Pointing to a man. Pankaj said. "He is the brother of my uncle's daughter". How is this man related to Pankaj ?

a. Nephew
b. Cousin
c. Uncle
d. Son

## Q21. Find the missing letter in the series:
## Y, W, U, S, ?, O

a. N
b. T

DOWNLOAD FROM : https://rrbexamportal.com/ COURTESY : RRB

DOWNLOAD FROM : https://rrbexamportal.com/

c. R
d. Q

## Q22.

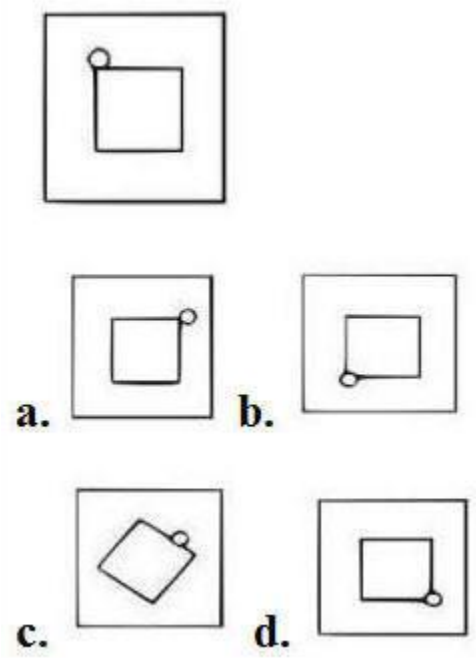

Choose the correct mirror image for the following figure.

## Q23. Read the following statements and the conclusions that follow. Decide which of the two conclusions follow from the given statements.

**Statements:**
• All the cots are hotels.
• All hotels are sheets.
**Conclusions:**
1. Some cots are not sheets.
2. Some sheets are cots.

a. Both conclusions 1 and 2 follow
b. only conclusion 2 follows
c. Either conclusion 1 or 2 follows
d. Only conclusion 1 follows

DOWNLOAD FROM : https://rrbexamportal.com/ COURTESY : RRB

DOWNLOAD FROM : https://rrbexamportal.com/

## Q24.

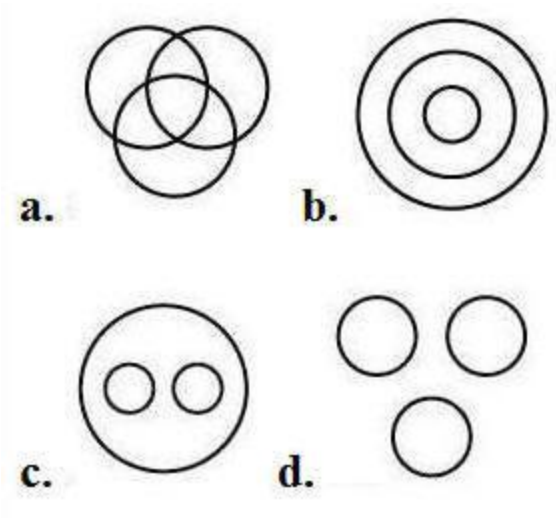

Choose the best suitable Venn diagram for the following. words:
## Amphibians, Tortoise, Crocodile

## Q25. A statement is followed by two arguments. Decide which of the arguments is/are strong with respect to the statement.

**Statement:** Should income tax be abolished in developed countries?
**Arguments:**
1. Yes, it will motivate to earn more.
2. No, people must learn to share their wealth for the betterment of other people.

a. Either argument 1 or 2 is strong
b. Only argument 1 is strong
c. Neither argument 1 nor 2 is strong
d. Only argument 2 is strong

## Q26.

DOWNLOAD FROM : https://rrbexamportal.com/ COURTESY : RRB

RRB Group D

Railway Recruitment Board

# RRB : Group-D Exam

- ***NEW*** (Notification) RRB Group D Post Recruitment-2018
- ***NEW*** Railways Group-D Papers
- ***NEW*** Apply Online
- Eligibility
- Vacancy List (Group-D)
- Selection Method For Group D
- Syllabus for Group D
- RRB Group-D Exam Study Kit
- रेलवे भर्ती बोर्ड Group-D परीक्षा अध्ययन सामग्री

CLICK HERE

**Disclaimer: rrbexamportal.com is not at associated with Railway Recruitment Board,**
**For RRB official website visit - www.rrcb.gov.in**

**Disclaimer: RRB EXAM PORTAL वेबसाइट किसी भी प्रकार से रेलवे भर्ती बोर्ड (RRB) के साथ संबद्ध नहीं है,**
**रेलवे भर्ती बोर्ड एवं भारतीय रेलवे की आधिकारिक वेबसाइट पर जाने के लिए www.rrcb.gov.in पर विजिट करें |**

DOWNLOAD FROM : https://rrbexamportal.com/

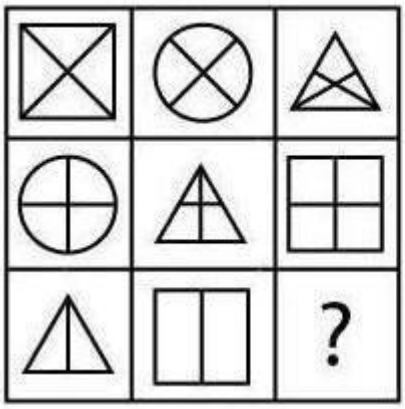


**Choose the correct picture that fit the blank place**

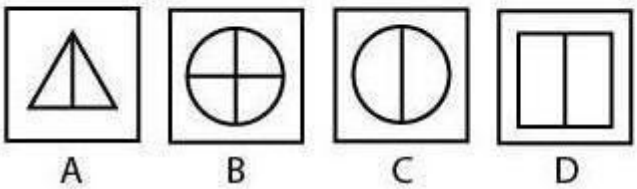


a. D
b. C
c. A
d. B

## Q27. Which one does not belong to the group ?

a. Panda Global
b. Rabbit
c. Avast
d. Kaspersky

## Q28. A statement followed by some conclusions are given below

**Statement:** Based on his performance, Rajesh got a poor rating in his office.

**Conclusions:**
I. Rajesh did not perform well.
II. The rating given to Rajesh was not up to the mark.

**Find which of the given conclusions logically follow from the given statement.**

DOWNLOAD FROM : https://rrbexamportal.com/ COURTESY : RRB

DOWNLOAD FROM : https://rrbexamportal.com/

a. Only conclusion I follows
b. Only conclusion II follow
c. Both I and II follow
d. Neither I nor II follows

## Q29. 7, 20, 46, 98, 202,

420
410
380
None of the above

## Q30. If KNIFE is coded as MPKHG, then what does the code DTGCF stand for ?

FVIEG
FVIEI1
BREAD
BRAED

## ANSWER:

**1. (a) 2. (c) 3. (c) 4. (c) 5. (b) 6. (a) 7. (b) 8. (a) 9. (a) 10. (b) 11. (d) 12. (a) 13. (c) 14. (d) 15. (a) 16. (d) 17. (a) 18. (a) 19. (c) 20. (b) 21. (d) 22. (a) 23. (b) 24. (c) 25. (b) 26. (b) 27. (b) 28. (c) 29. (b) 30. (c)**

DOWNLOAD FROM : https://rrbexamportal.com/ COURTESY : RRB

# RRB EXAMS
## PRINTED STUDY NOTES

| | | |
|---|---|---|
| Railway Recruitment Board (RRB) NTPC Exams Study Kit | English | CLICK HERE |
| रेलवे भर्ती बोर्ड एनटीपीसी (NTPC) परीक्षा अध्ययन सामग्री | हिन्दी | CLICK HERE |
| RRB Loco Pilot (ALP) Exam Study Kit | English | CLICK HERE |
| रेलवे भर्ती बोर्ड लोको पायलट (ALP) परीक्षा अध्ययन सामग्री | हिन्दी | CLICK HERE |
| RRB Group-D Exam Study Kit | English | CLICK HERE |
| रेलवे भर्ती बोर्ड Group-D परीक्षा अध्ययन सामग्री | हिन्दी | CLICK HERE |
| Study Kit for RRB JE (Junior Engineer) Exam | English | CLICK HERE |
| आरआरबी जूनियर इंजीनियर परीक्षा (चरण -1) अध्ययन किट | हिन्दी | CLICK HERE |
| **IAS EXAMS STUDY MATERIALS** | | |
| Study Kit for IAS (Pre) GENERAL STUDIES Paper-1 (GS) | English | CLICK HERE |
| Study Kit for IAS (Pre) CSAT Paper-2(Aptitude) | English | CLICK HERE |
| सामान्य अध्ययन (GS) प्रारंभिक परीक्षा (Pre) पेपर-1 | हिन्दी | CLICK HERE |
| आई. ए. एस. (सी-सैट) प्रांरभिक परीक्षा पेपर -2 | हिन्दी | CLICK HERE |
| Gist of NCERT Study Kit For UPSC Exams | English | CLICK HERE |